# LOS NÚMEROS DEL 11 AL 15

OA N° 6: Emplear los números para contar, identificar y cuantificar hasta el número 5 e indicar orden y posición de algunos elementos en situaciones cotidianas.

Habilidad: Emplear los números

OA N° 7: Representar números y cantidades hasta el 5 en forma concreta, pictórica y simbólica.

Habilidad: Representar números y cantidades

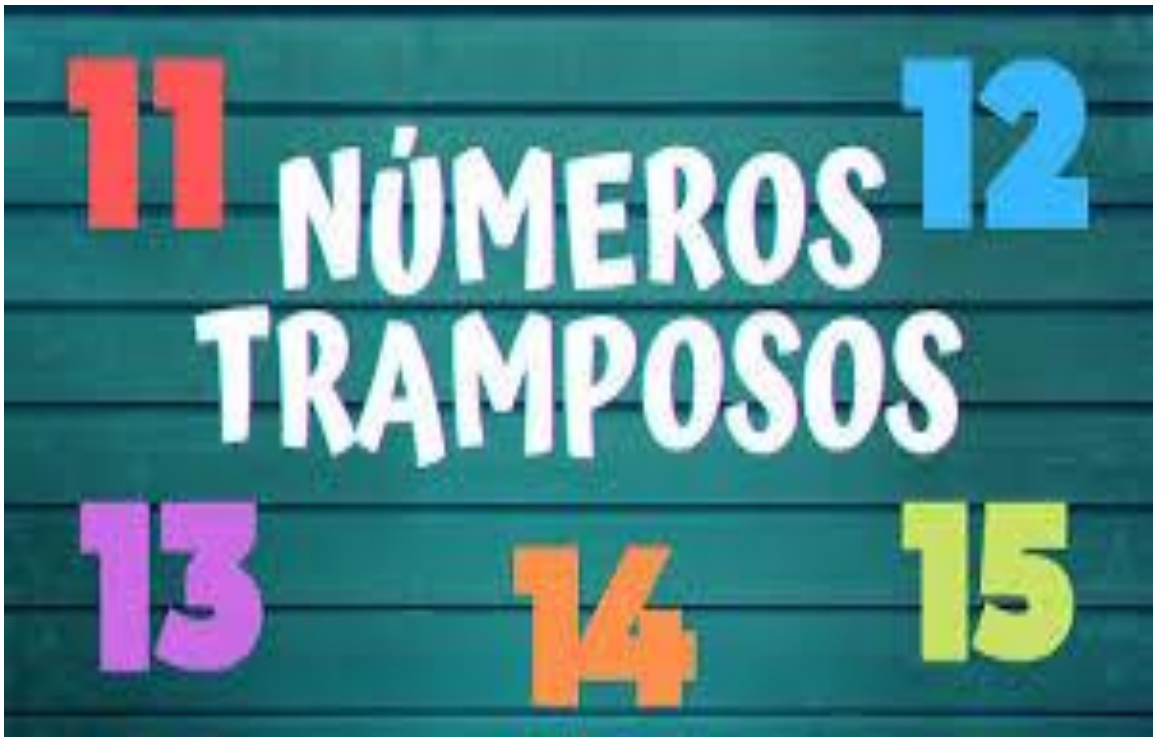

COLEGIO BICENTENARIO ESPAÑA

# Repasa los siguientes números

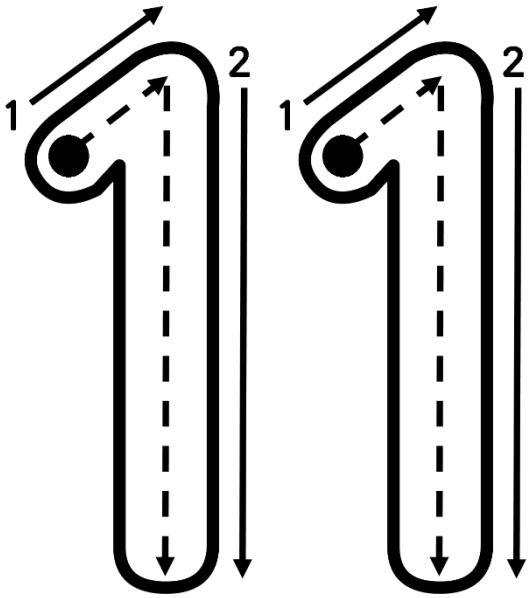


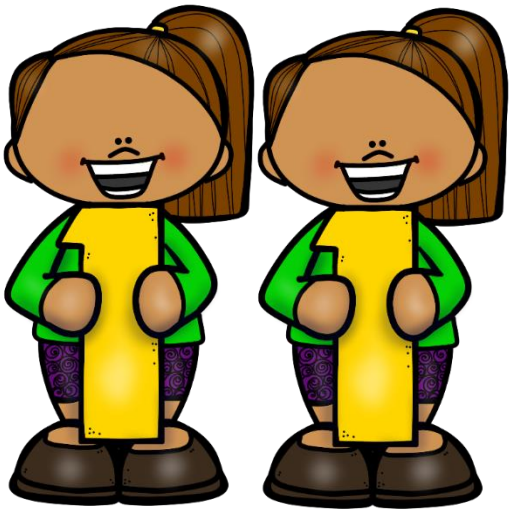

once

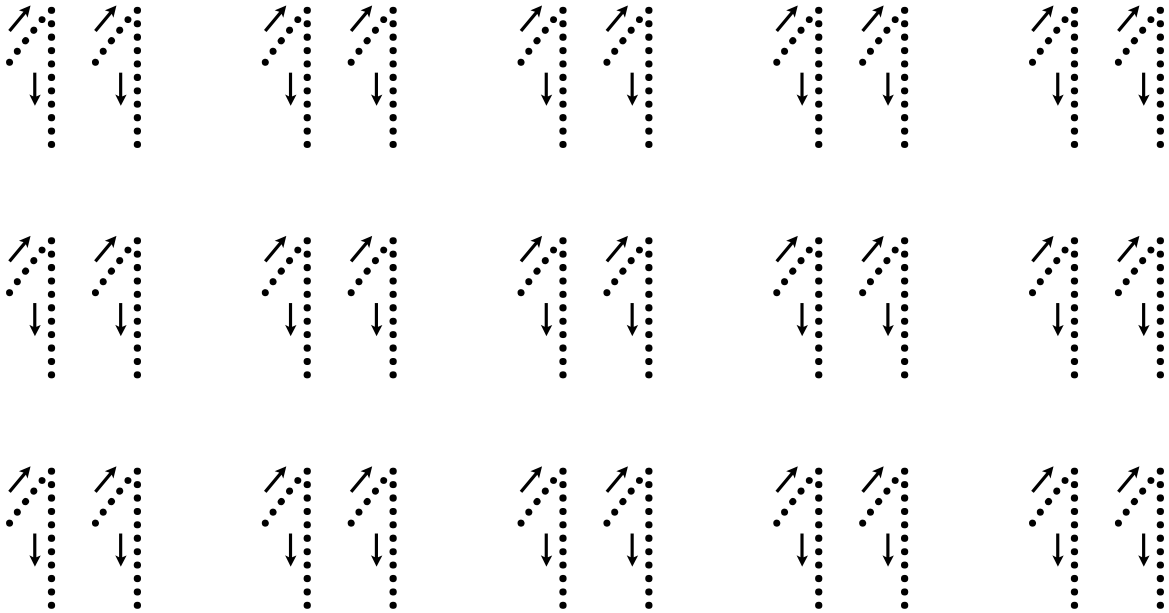

http://www.actividadesdeinfantilyprimaria.com

COLEGIO BICENTENARIO ESPAÑA

# Repasa los siguientes números

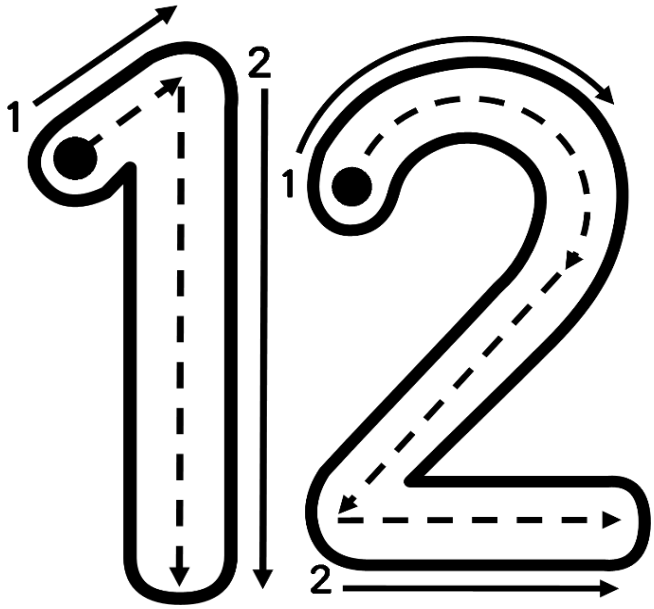


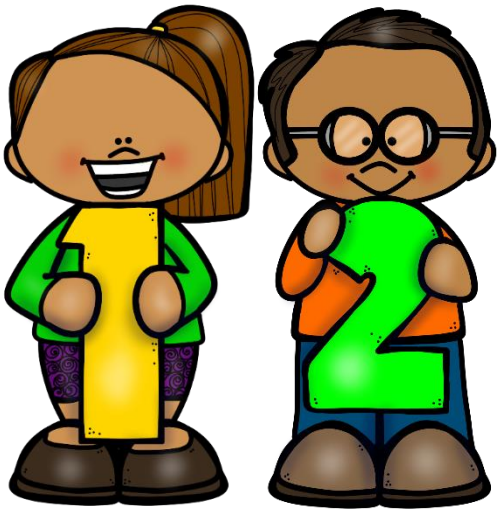

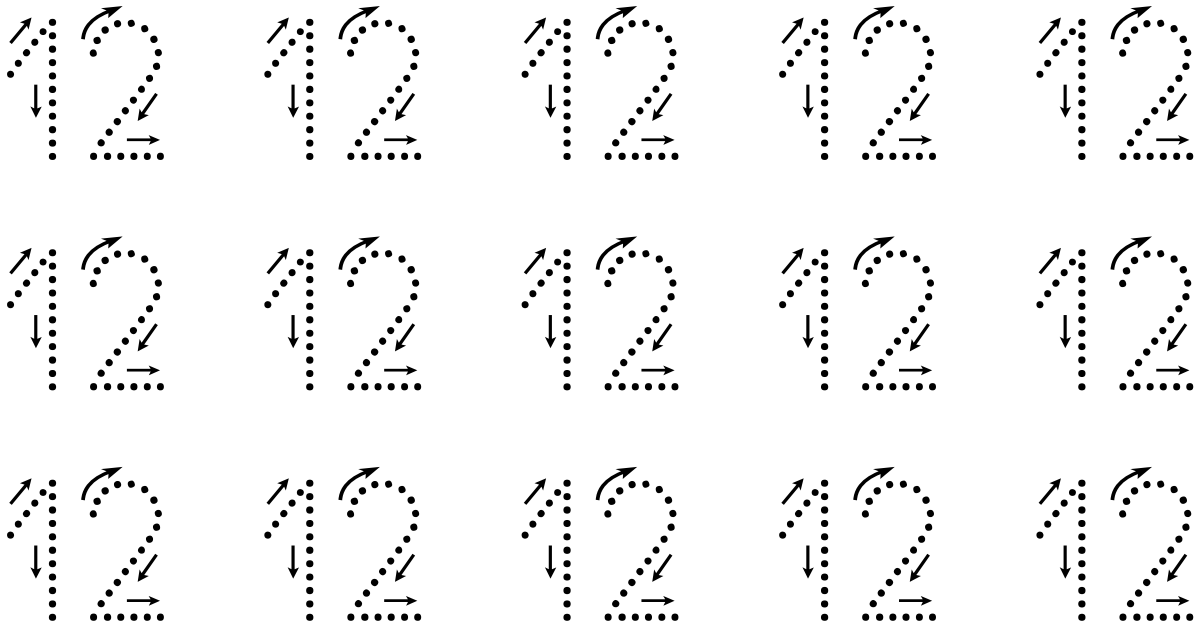

doce

http://www.actividadesdeinfantilyprimaria.com

COLEGIO BICENTENARIO ESPAÑA

# Repasa los siguientes números

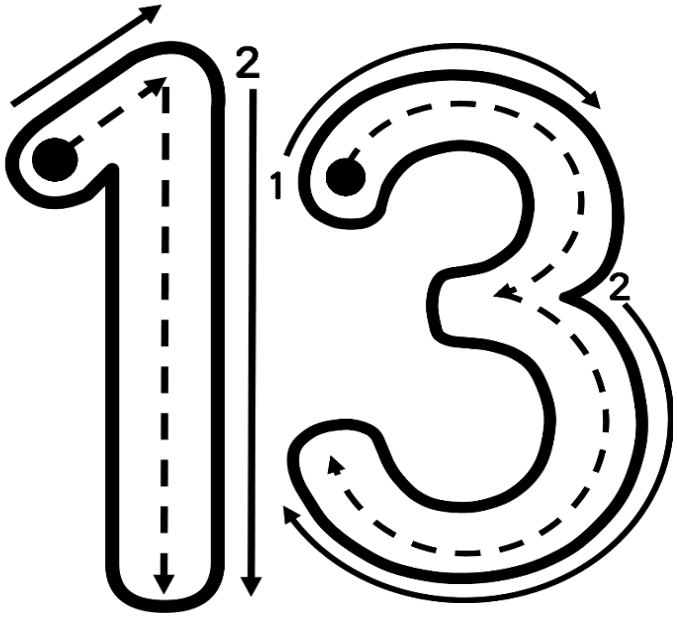


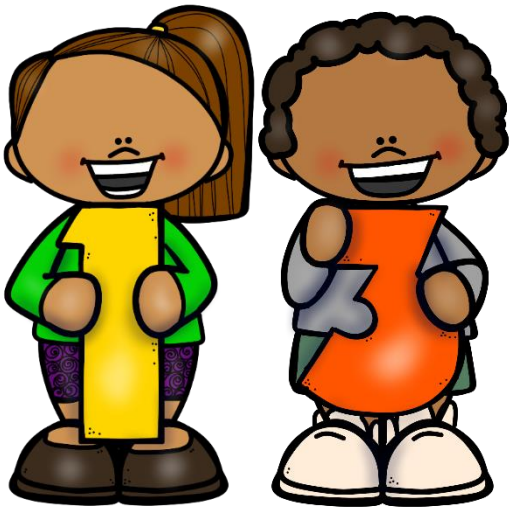

trece

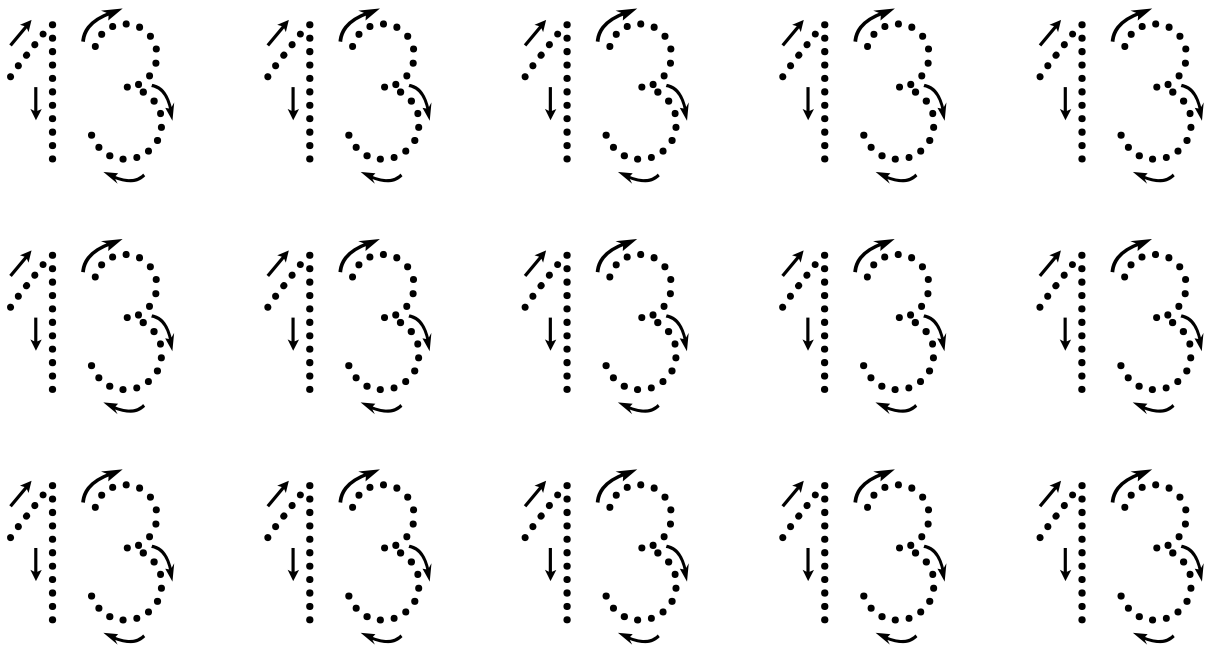

http://www.actividadesdeinfantilyprimaria.com

COLEGIO BICENTENARIO ESPAÑA

# Repasa los siguientes números

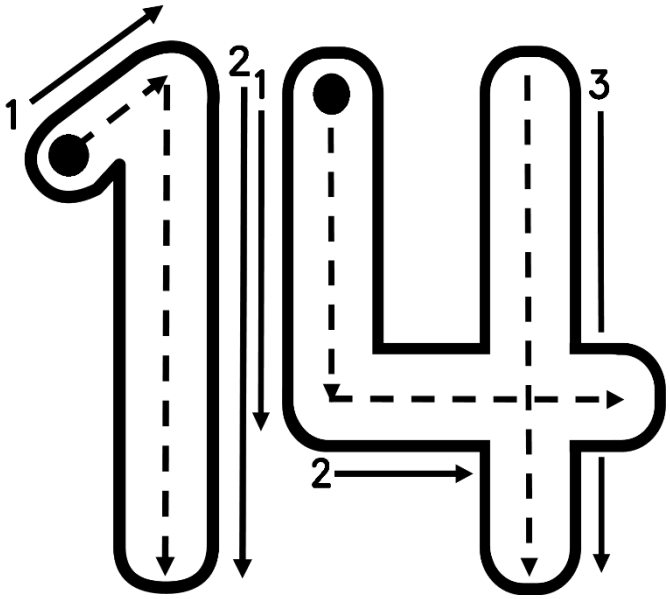


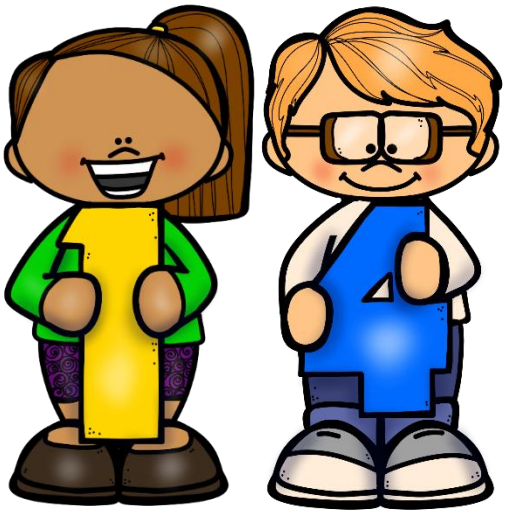

catorce

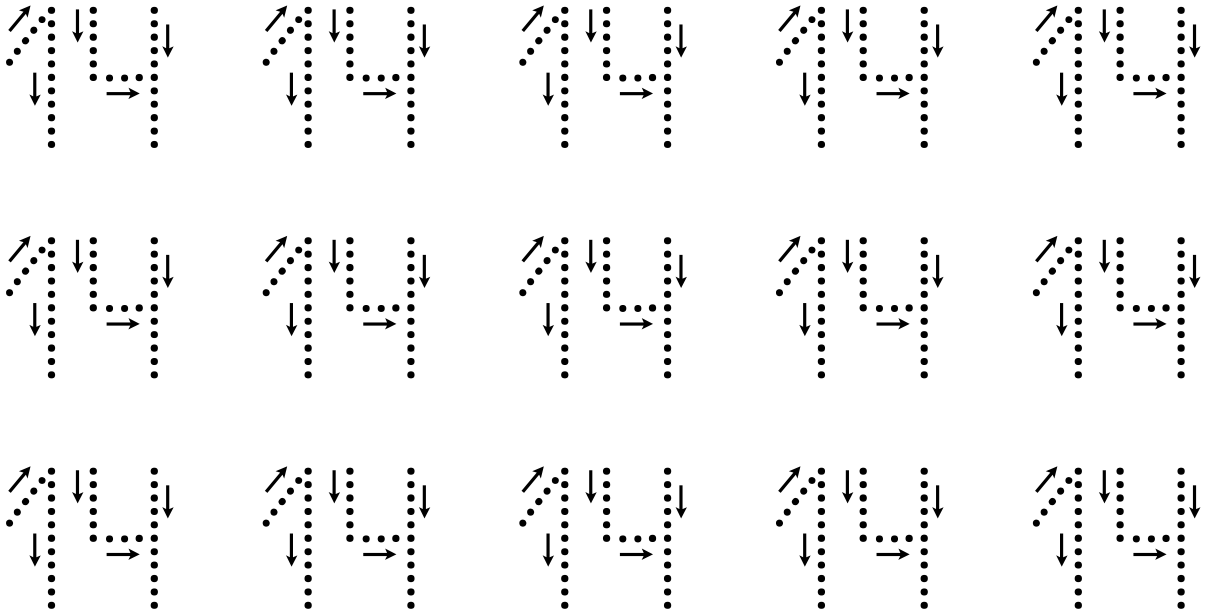

http://www.actividadesdeinfantilyprimaria.com

COLEGIO BICENTENARIO ESPAÑA

# Repasa los siguientes números

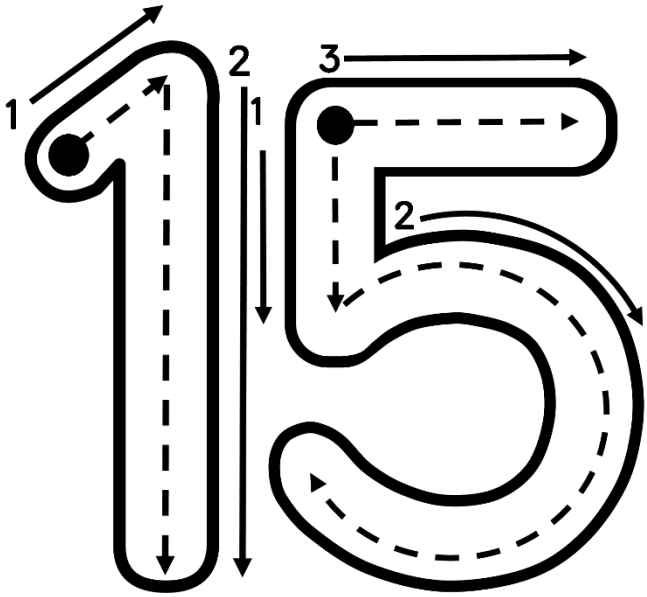


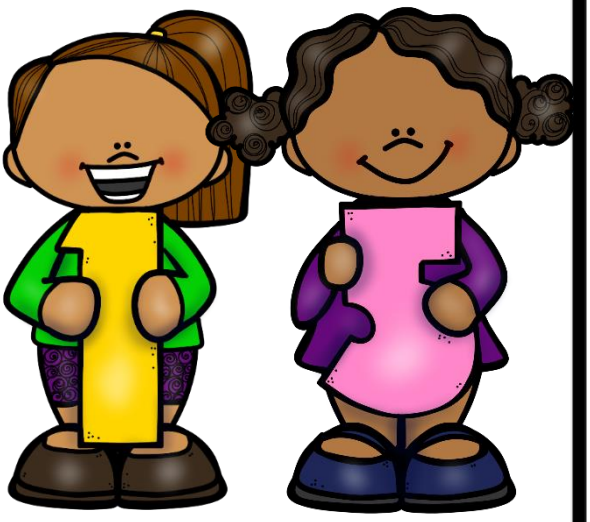

quince

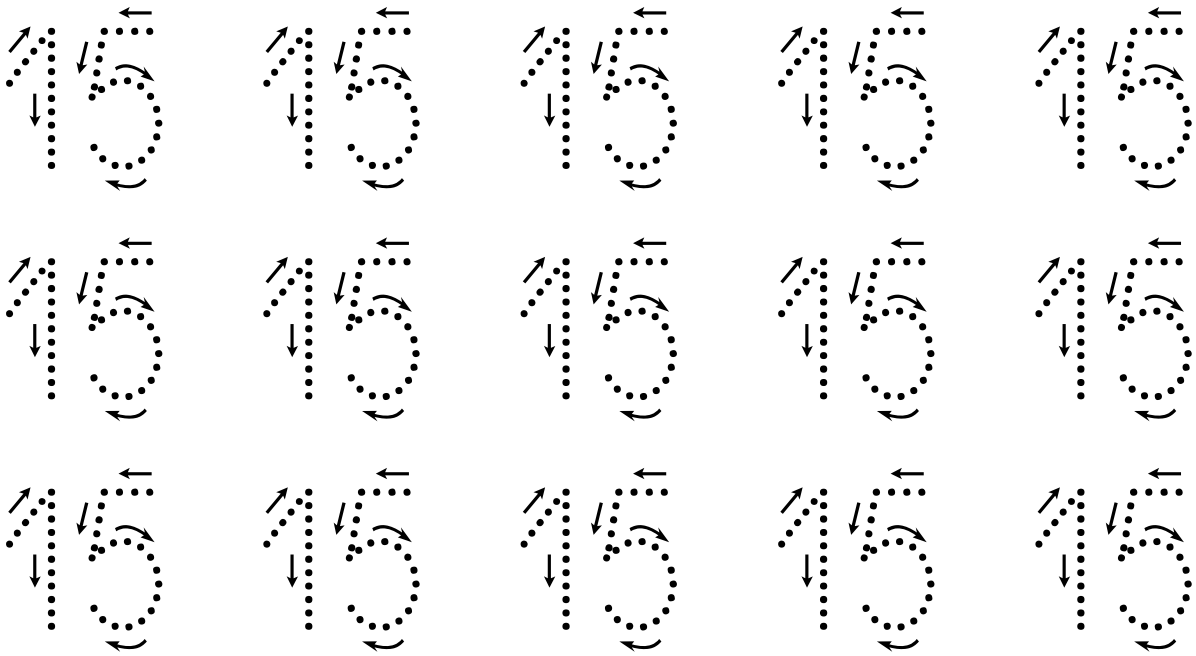

http://www.actividadesdeinfantilyprimaria.com

COLEGIO ESPAÑA
NIVEL PARVULARIO

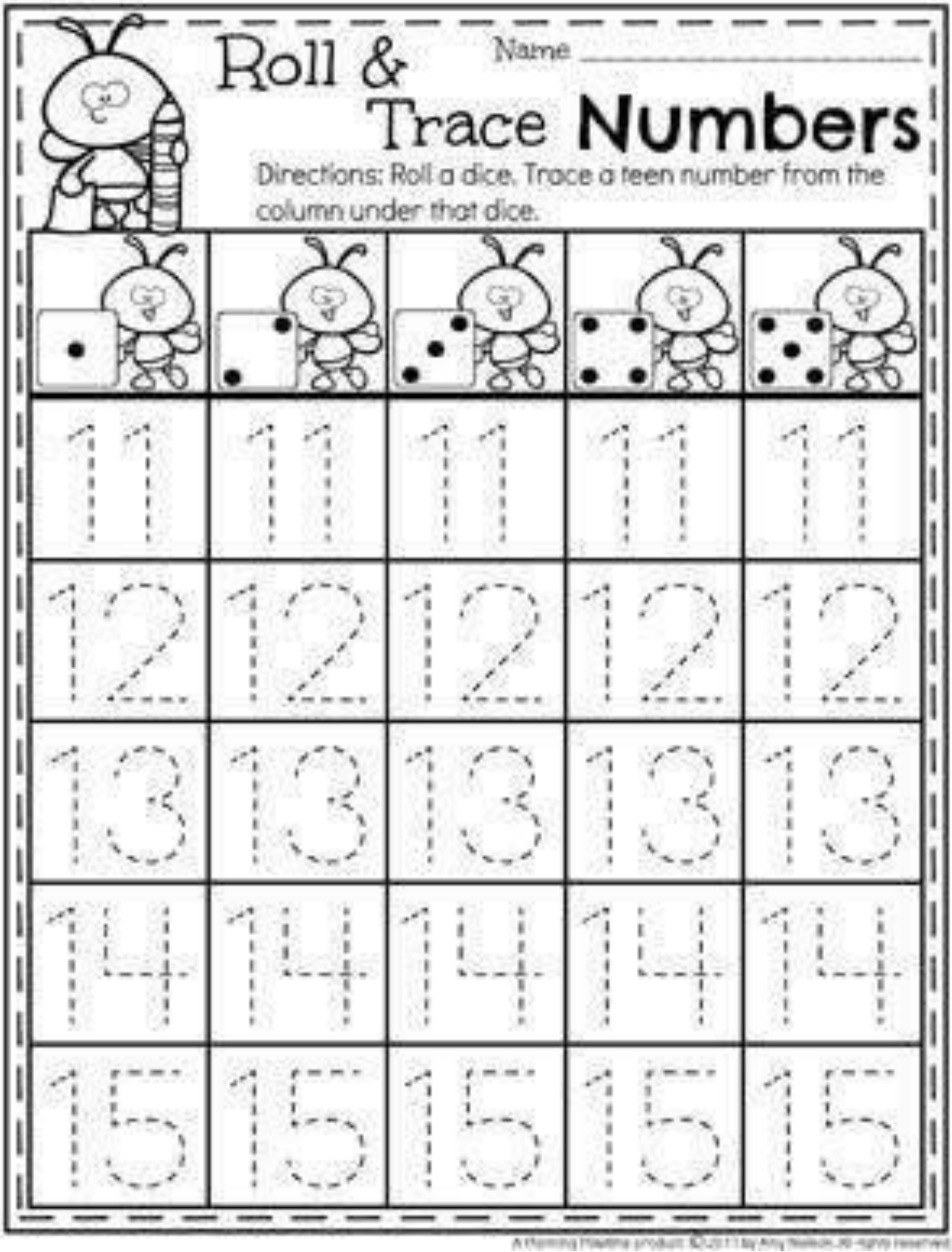

COLEGIO ESPAÑA
NIVEL PARVULARIO

| | | | | | |
|---|---|---|---|---|---|
| 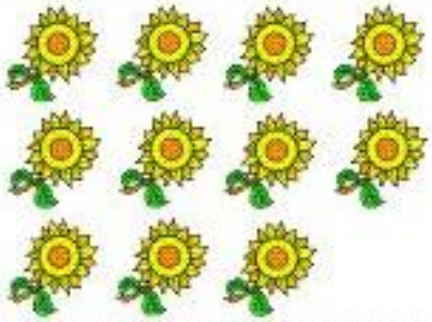 | 11 | 11 | 11 | 11 | 11 |
| | | | | | |
| 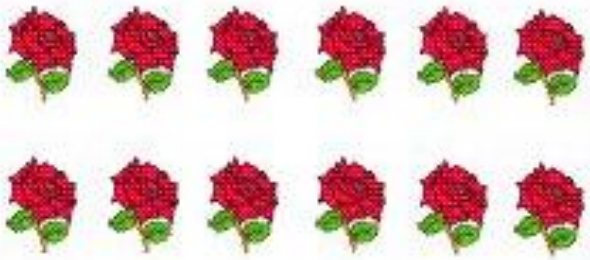 | 12 | 12 | 12 | 12 | 12 |
| | | | | | |
| 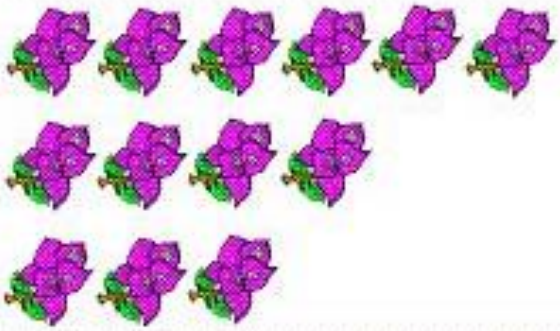 | 13 | 13 | 13 | 13 | 13 |
| | | | | | |
| 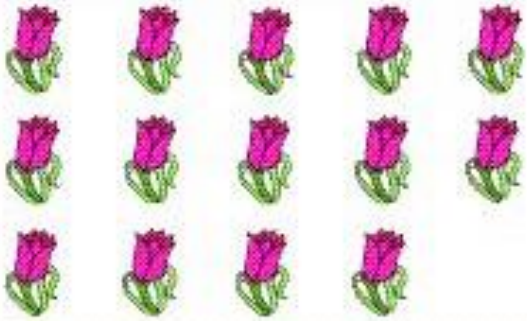 | 14 | 14 | 14 | 14 | 14 |
| | | | | | |
| 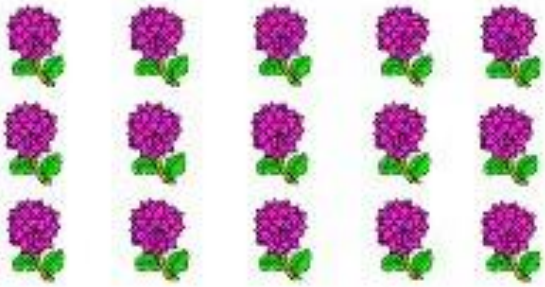 | 15 | 15 | 15 | 15 | 15 |
| | | | | | |

Name _____ Skill: Counting 11-15

Circle the correct number of objects.

11

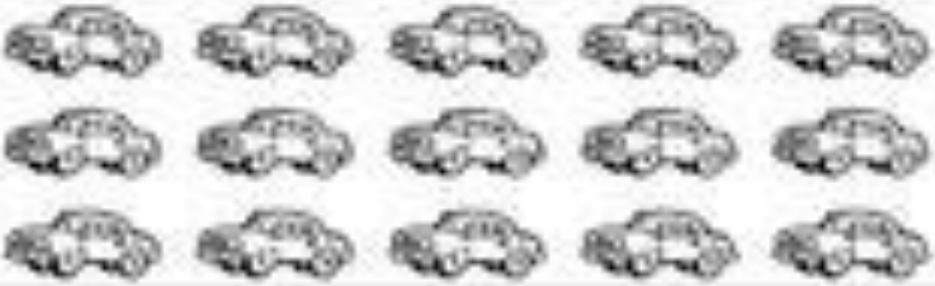

12

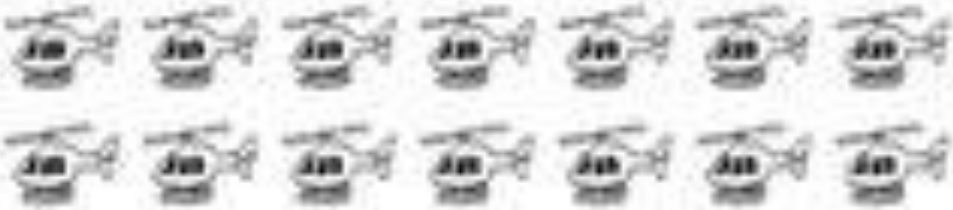

13

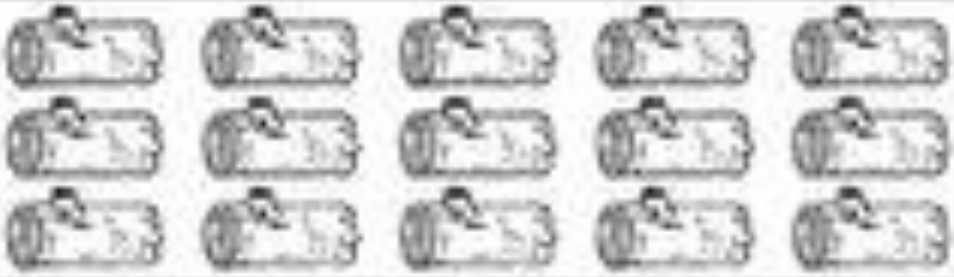

14

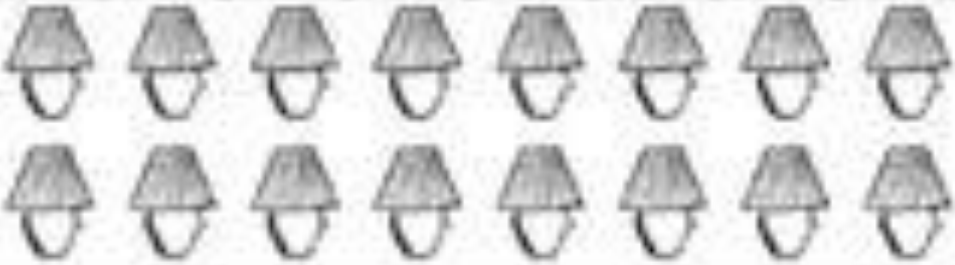

15

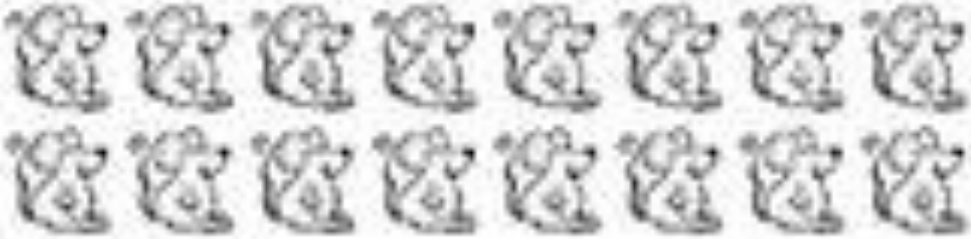

© Teacher's Friend, a Scholastic Company

**Name** _____

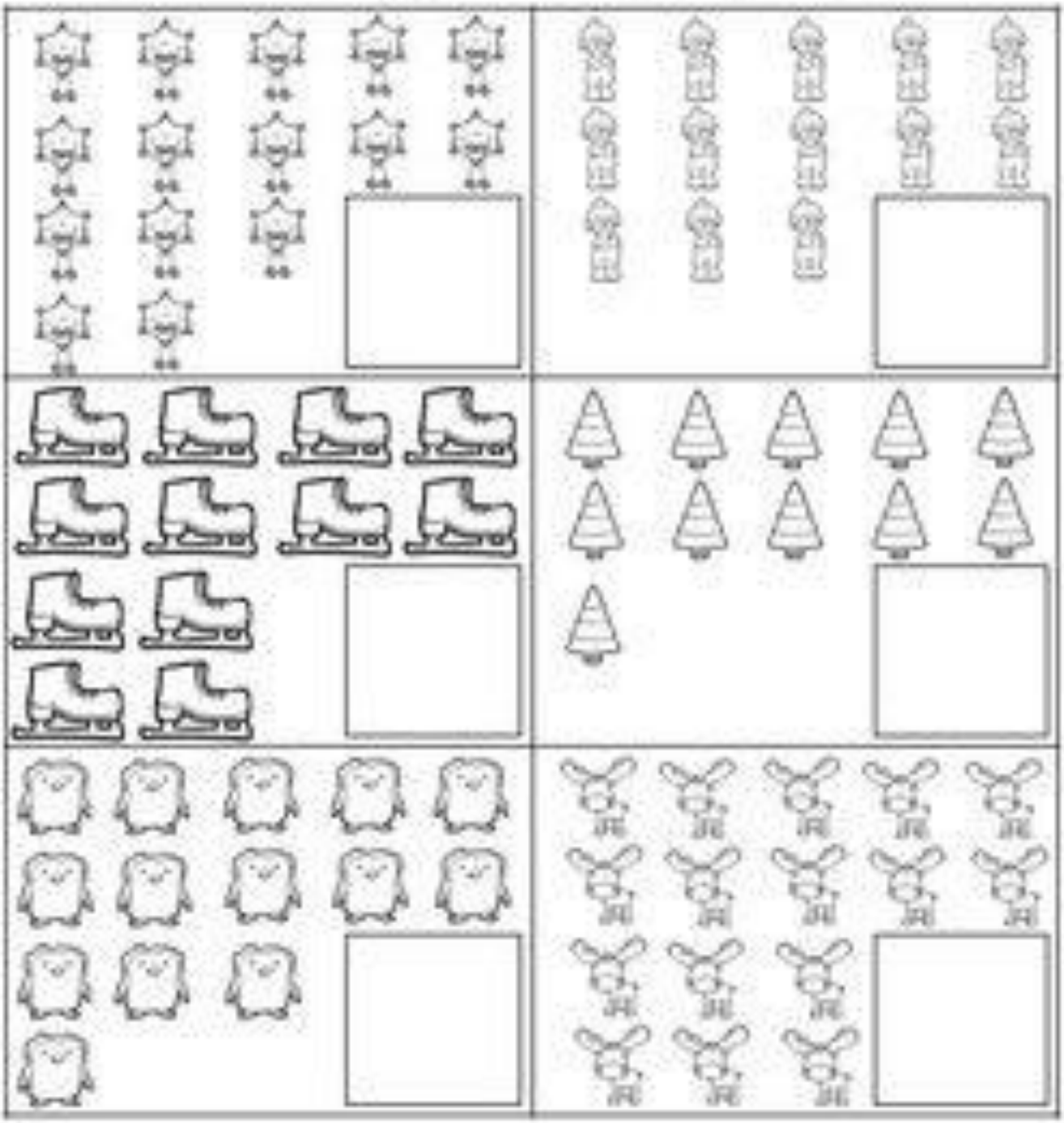

Cut the numbers and glue next to the quantity that is the same.

© 2017 Kool Kindergarten

| | | | | | |
|---|---|---|---|---|---|
| 15 | 11 | 16 | 13 | 14 | 12 |

COLEGIO ESPAÑA
NIVEL PARVULARIO

Name _____

# Firefly Counting

## Place Value

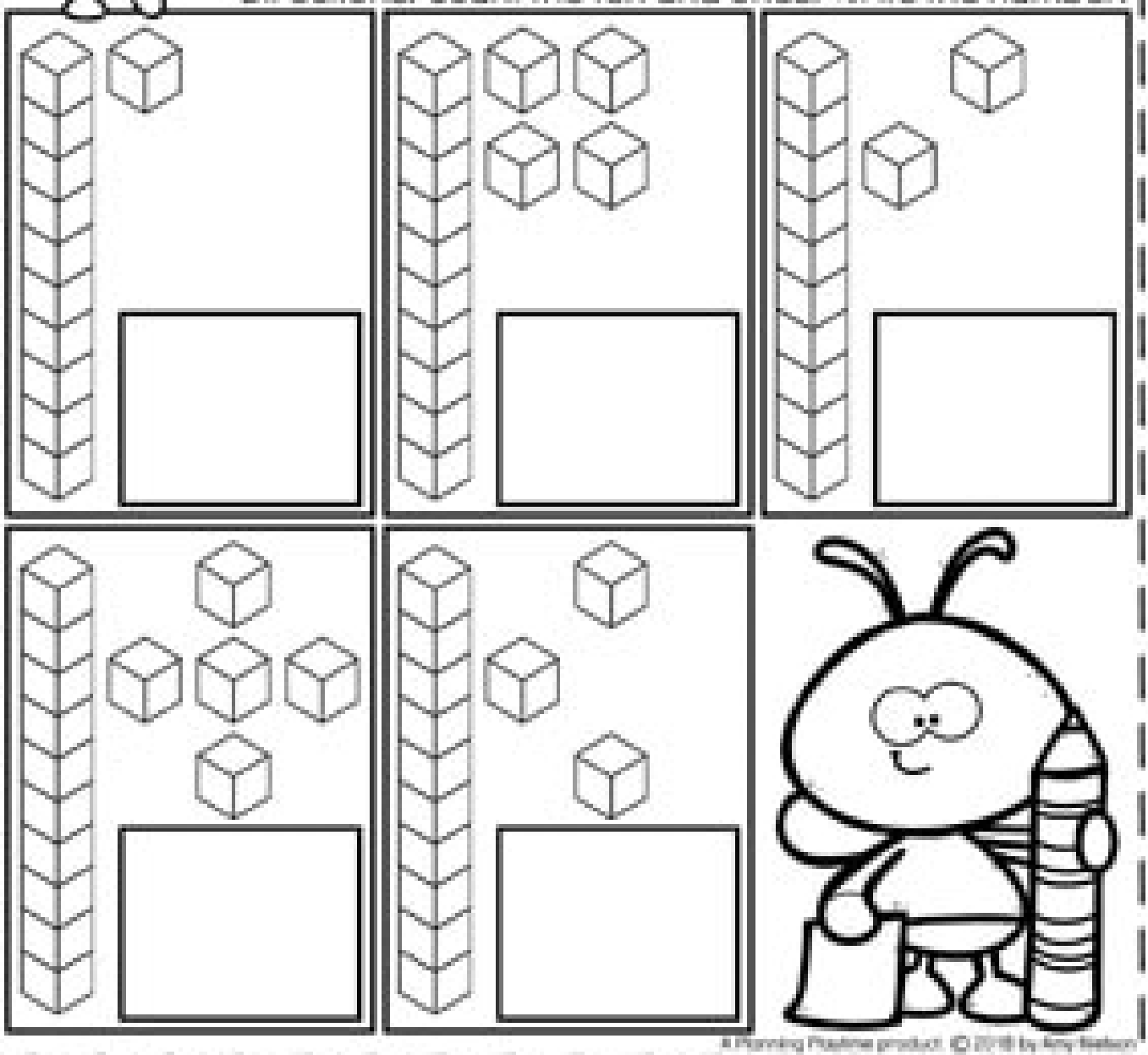

Directions: Count the ten and ones. Write the number.

A Planning Playtime product © 2018 by Amy Redson

| | | | | |
|---|---|---|---|---|
| 11 | 12 | 13 | 14 | 15 |

COLEGIO ESPAÑA
NIVEL PARVULARIO

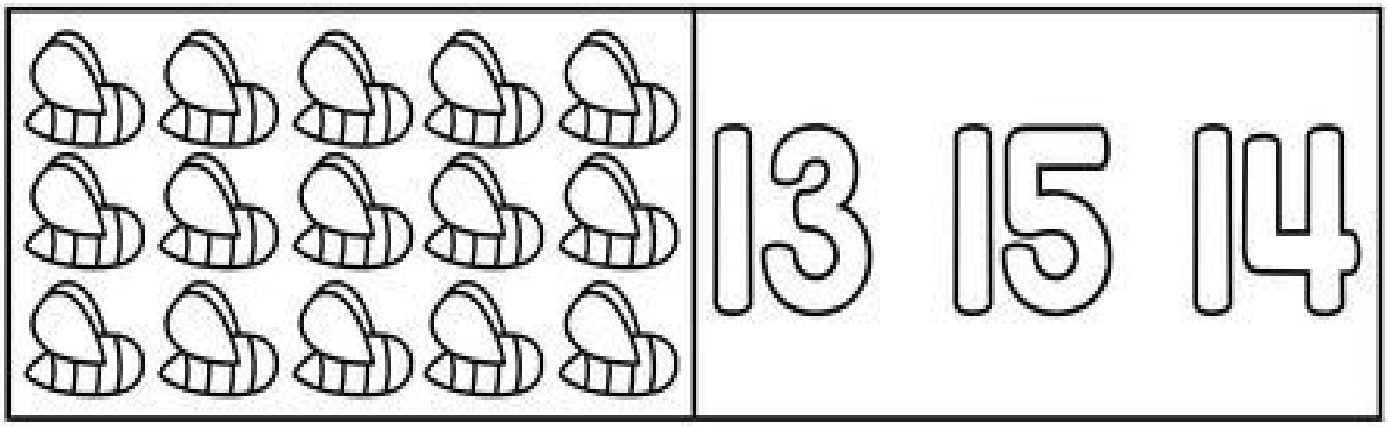


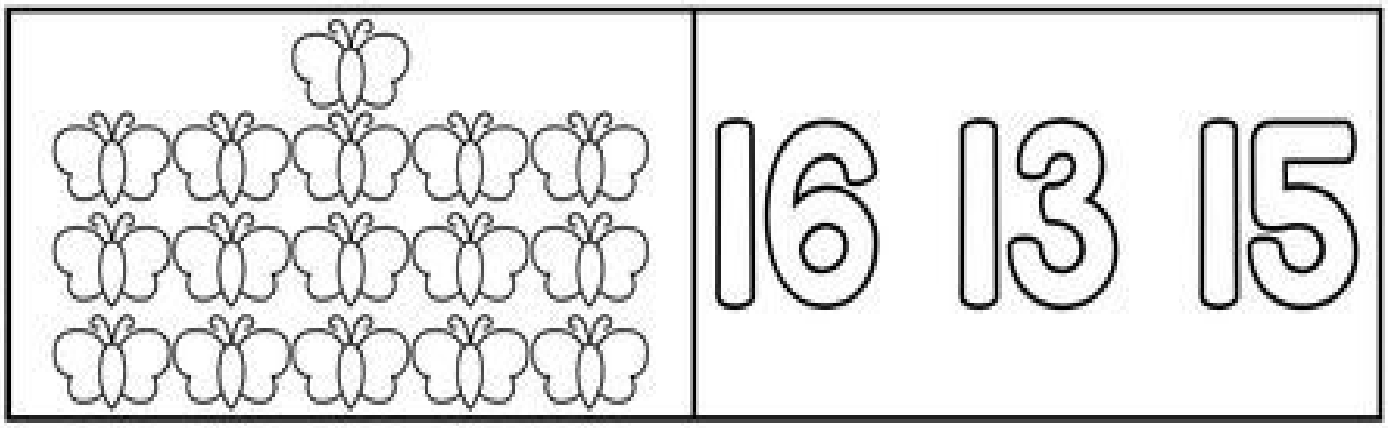


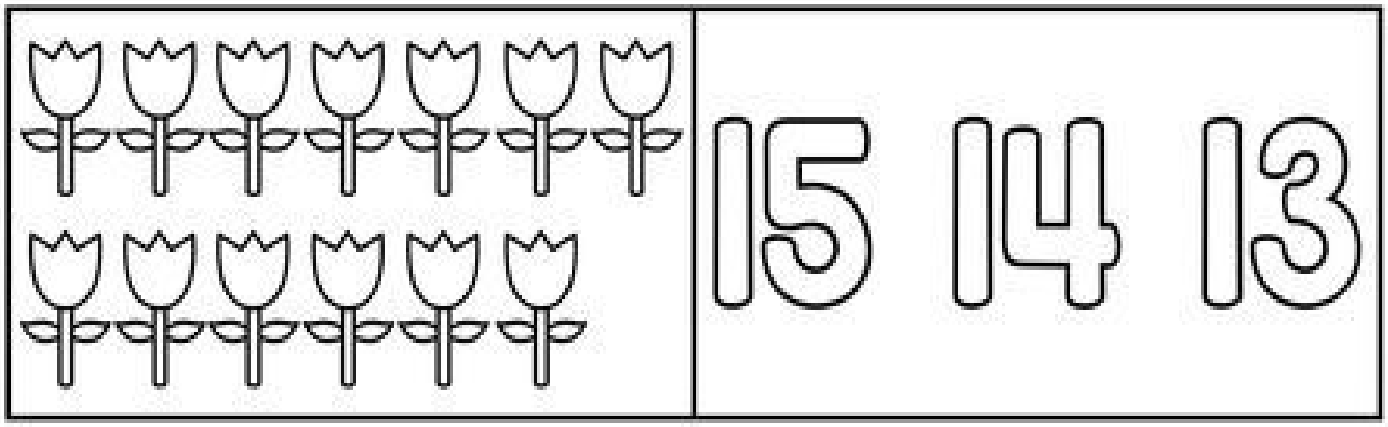


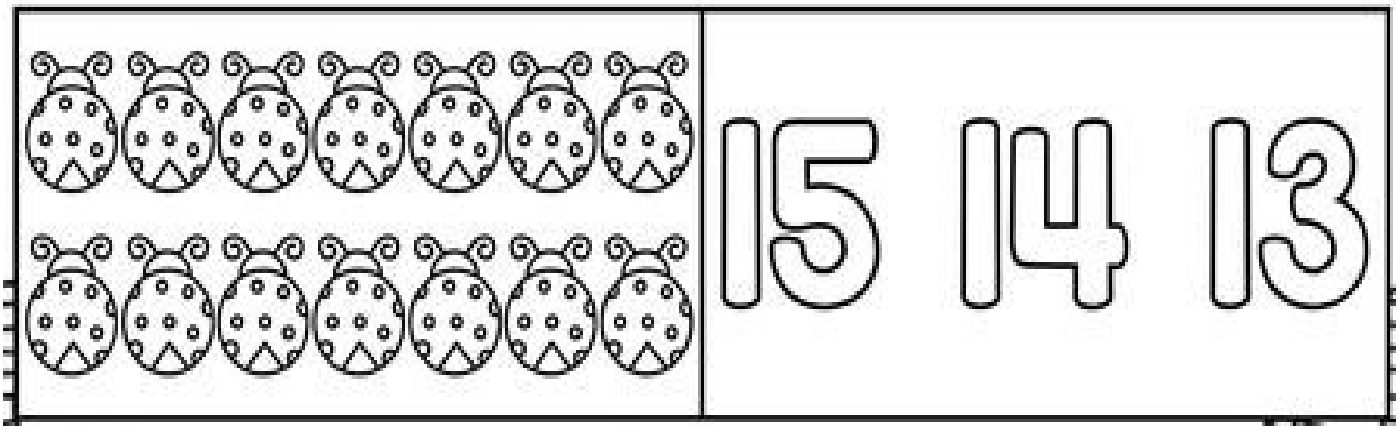

COLEGIO ESPAÑA
NIVEL PARVULARIO

# A contar...

- Colorea la cantidad de elementos que te indica el número.

| 15 | 13 | 12 | 14 |
|---|---|---|---|
| 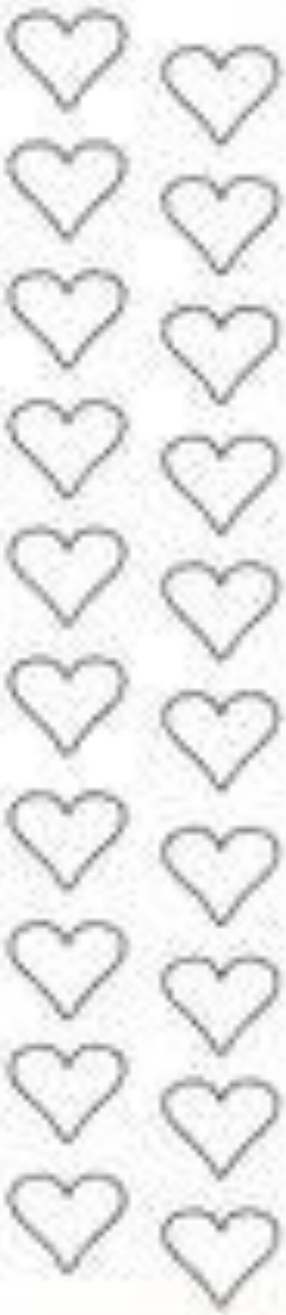 | 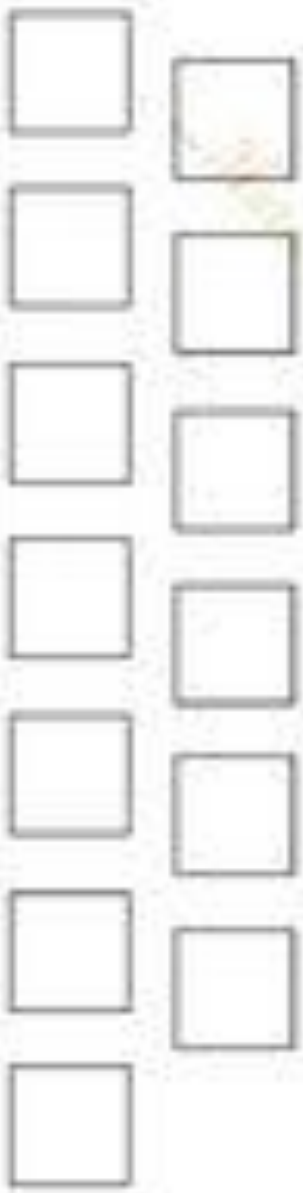 | 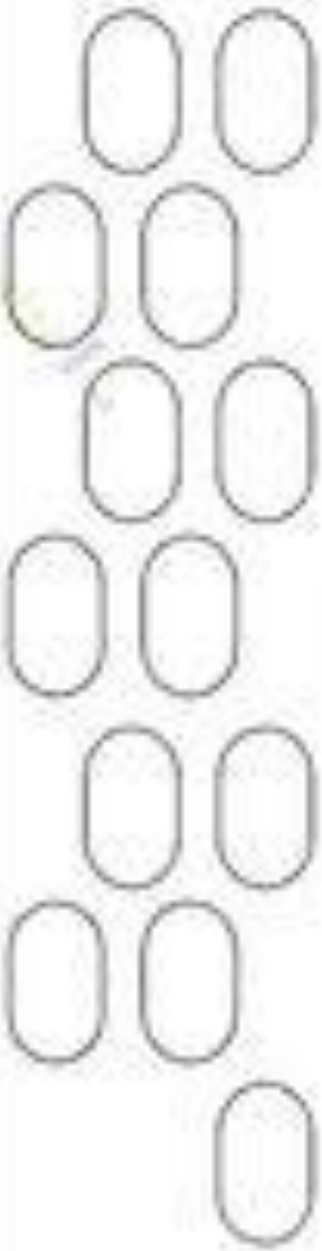 | 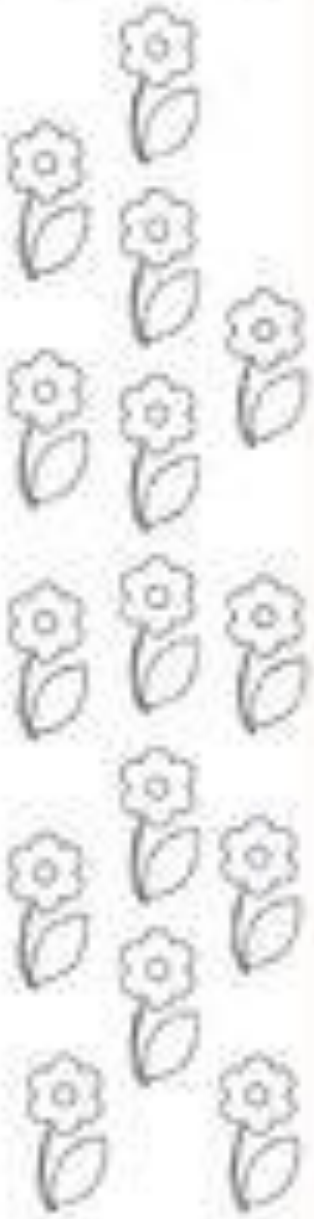 |

# ¿Qué números faltan?

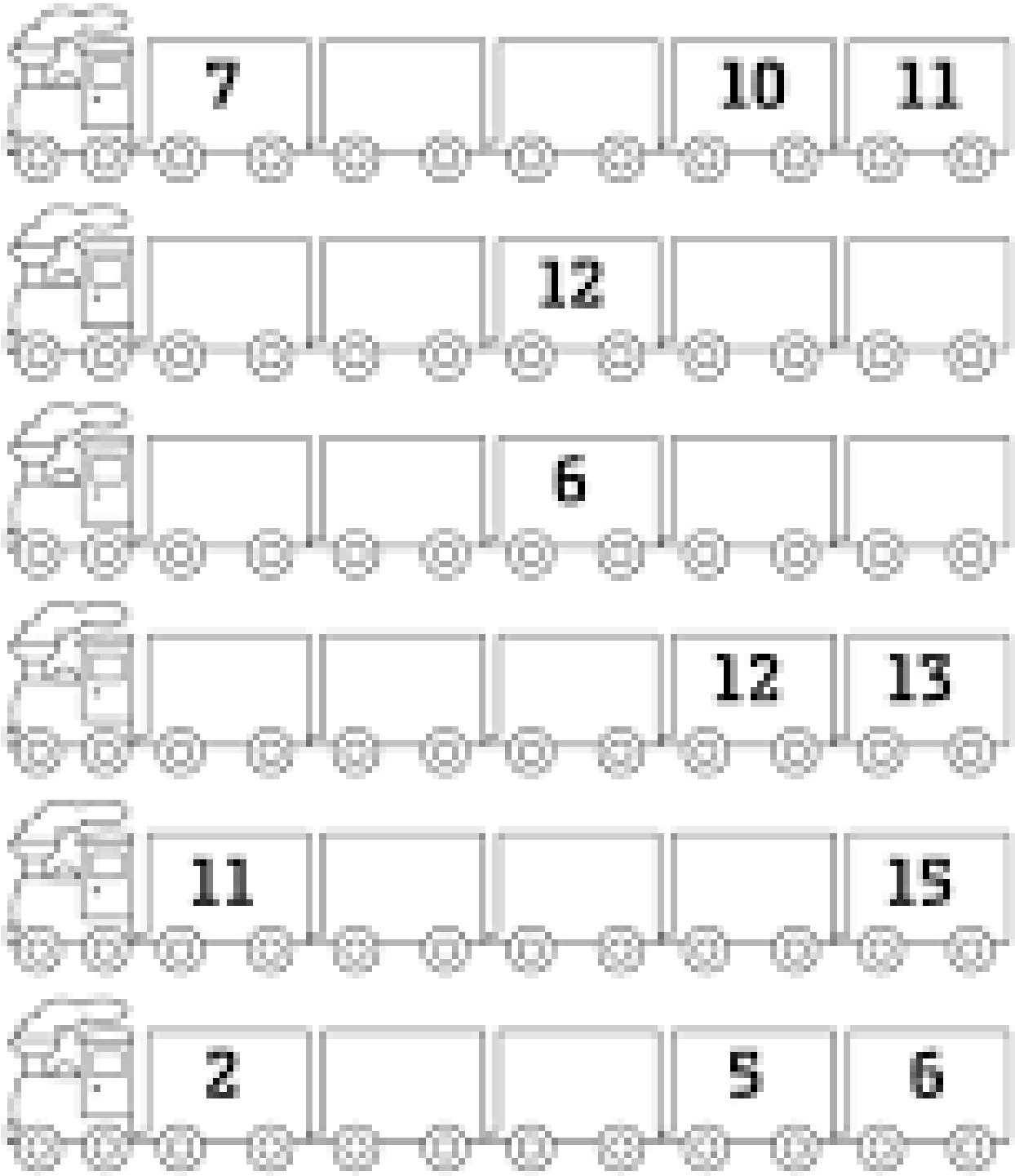

Escribe los números que faltan en cada tren.

Name _____ Skill: Counting 11-15

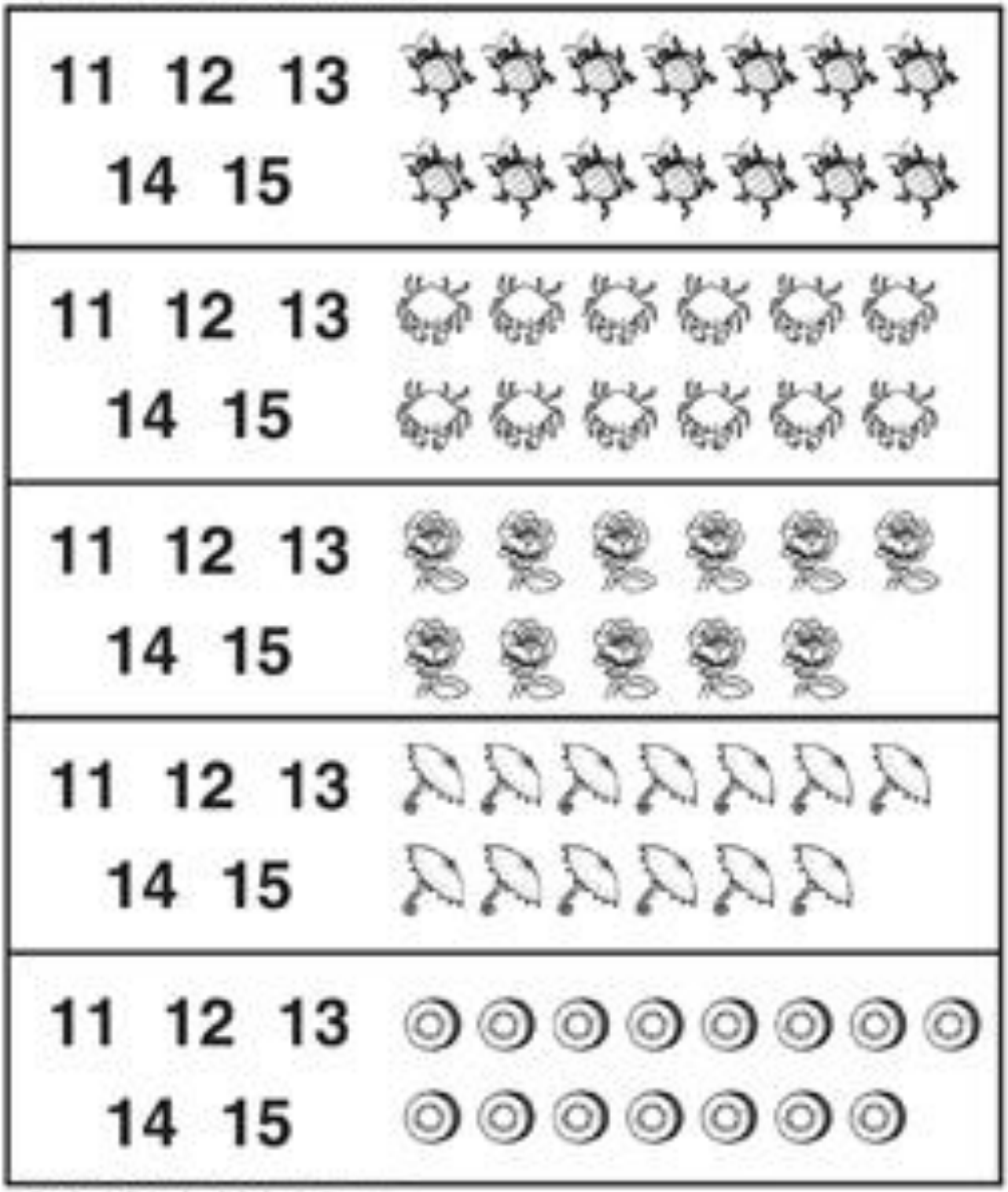

**Count the number of objects in each row.**
**Circle the correct numeral.**

© Teacher's Friend, a Scholastic Company

COLEGIO ESPAÑA
NIVEL PARVULARIO

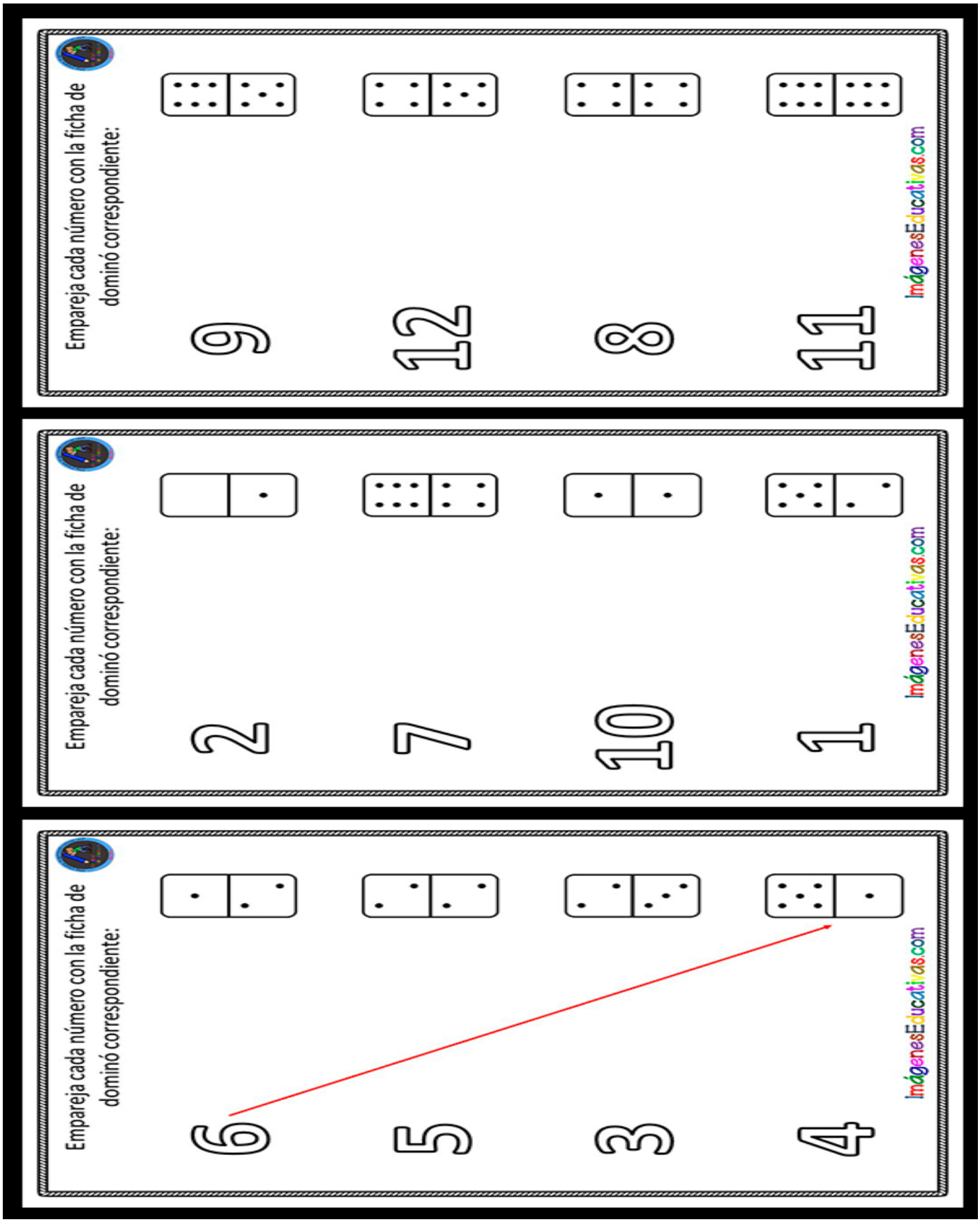

# NÚMEROS DEL 11 AL 15

Completa la serie numérica con las fichas de abajo para que el astronauta pueda llegar a los distintos planetas.

| | | | | | | |
|---|---|---|---|---|---|---|
| 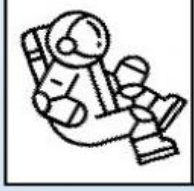 | 11 | | 13 | 14 | 15 | 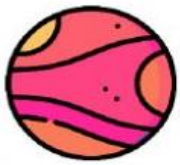 |
| 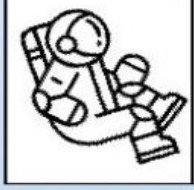 | | 12 | | 14 | 15 | 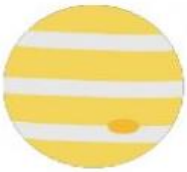 |
| 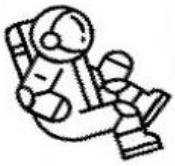 | 11 | | 13 | | 15 | 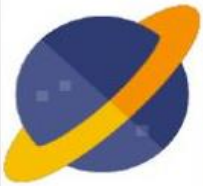 |
| 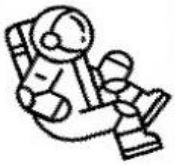 | 11 | 12 | | 14 | | 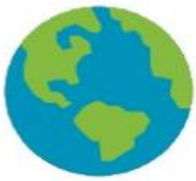 |

| | | | | | | |
|---|---|---|---|---|---|---|
| 13 | 12 | 14 | 12 | 11 | 15 | 13 |

# El que va antes y después

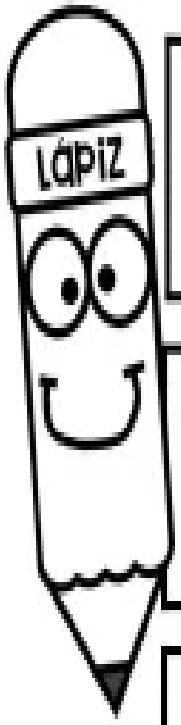

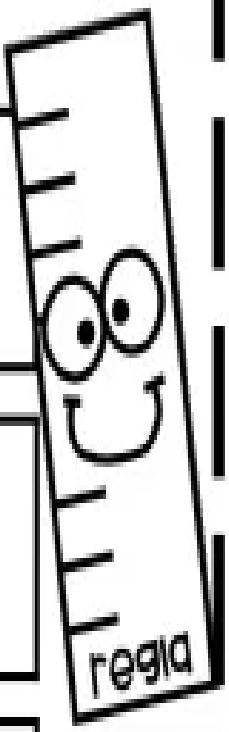

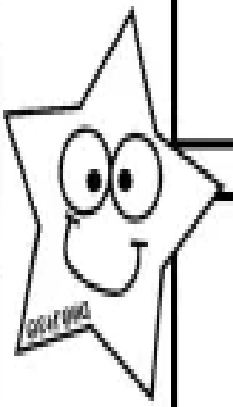

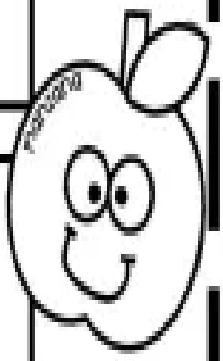

Instrucciones: en cada espacio escribe el numero que va antes y el que sigue después, observa el ejemplo

| | | |
|---|---|---|
| 9 | 10 | 11 |
| | 16 | |
| | 13 | |
| | 19 | |

| | | |
|---|---|---|
| | 7 | |
| | 15 | |
| | 12 | |
| | 8 | |

@mundo didáctico

name: _____

# Colour by NUMBERS

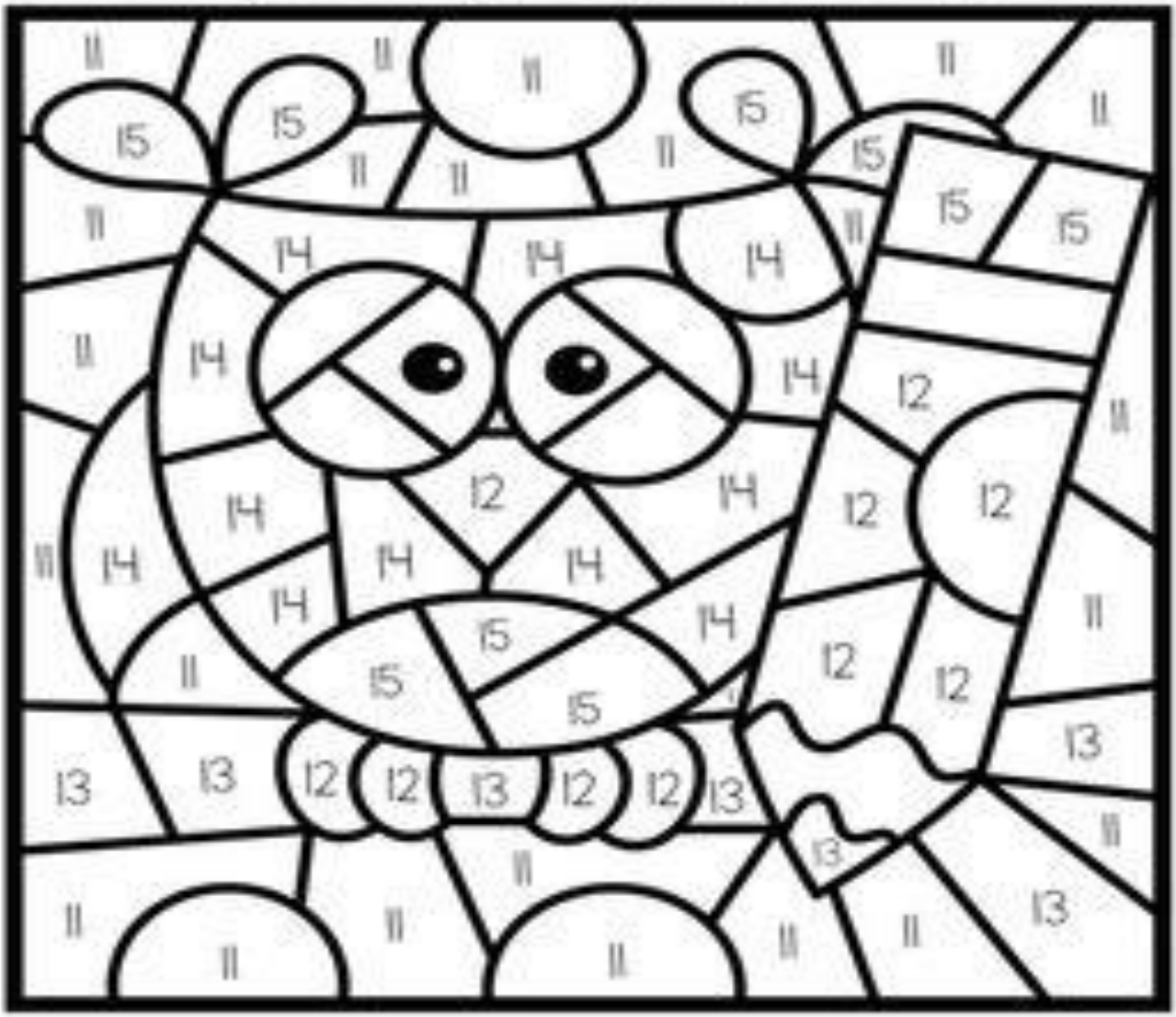

11 blue
12 yellow
13 brown
14 purple
15 pink